UNIVERSITY OF CAMBRIDGE INTERNATIONAL EXAMINATIONS
General Certificate of Education Advanced Subsidiary Level and Advanced Level

GEOGRAPHY **9696/22**

Paper 2 Advanced Physical Options **October/November 2012**

INSERT

1 hour 30 minutes

READ THESE INSTRUCTIONS FIRST

This Insert contains all the Figures referred to in the questions.

This document consists of **4** printed pages.

© UCLES 2012

UNIVERSITY of CAMBRIDGE
International Examinations

Fig. 1 for Question 1

The destruction of tropical rainforests

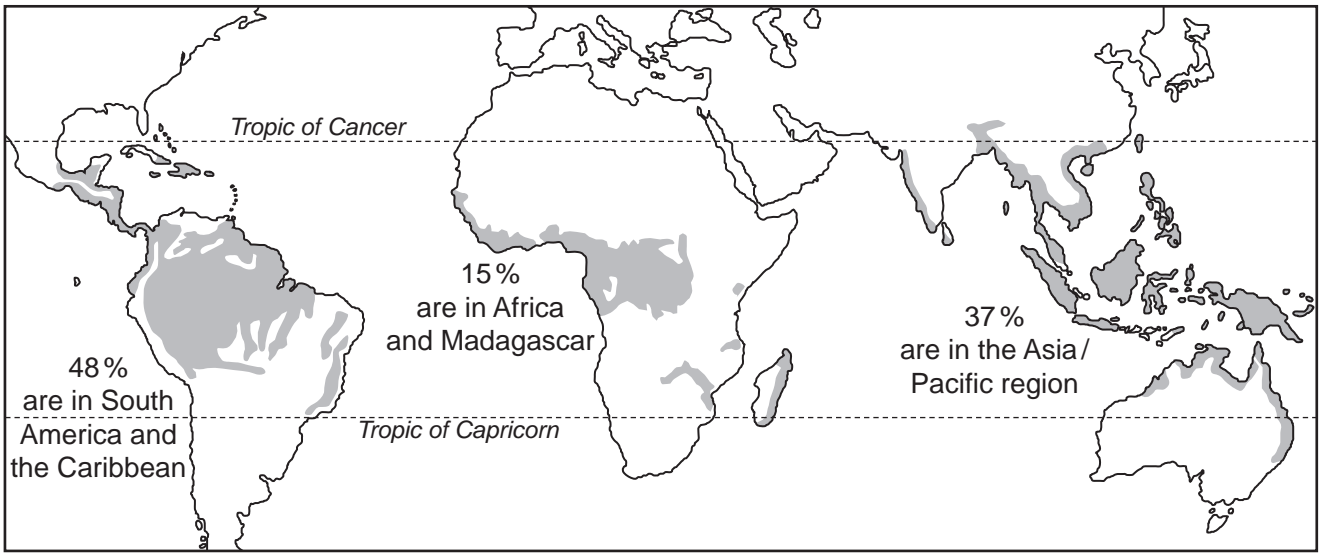

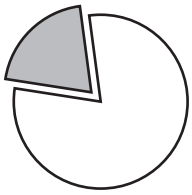

15 %
of man-made
CO_2 emissions
are absorbed
by the forests

An area of tropical
forest the size of
England (130 000 km^2)
is lost every year

20 bn
tonnes of water
rise daily from the
Amazon rainforest

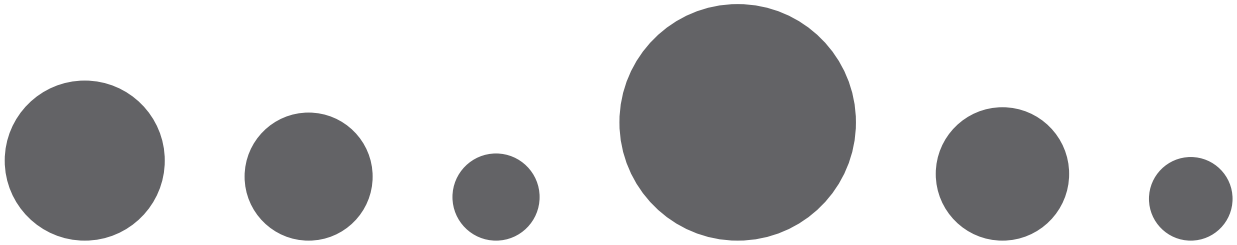

How we are destroying the rainforests

commercial crops **20 %**

cattle ranching **12 %**

fuel wood and non-timber products for domestic use **6 %**

smallholder farming **42.5 %**

commercial logging **14 %**

fuel wood and charcoal (traded) **5.5 %**

Fig. 2 for Question 3

Coral reefs under threat

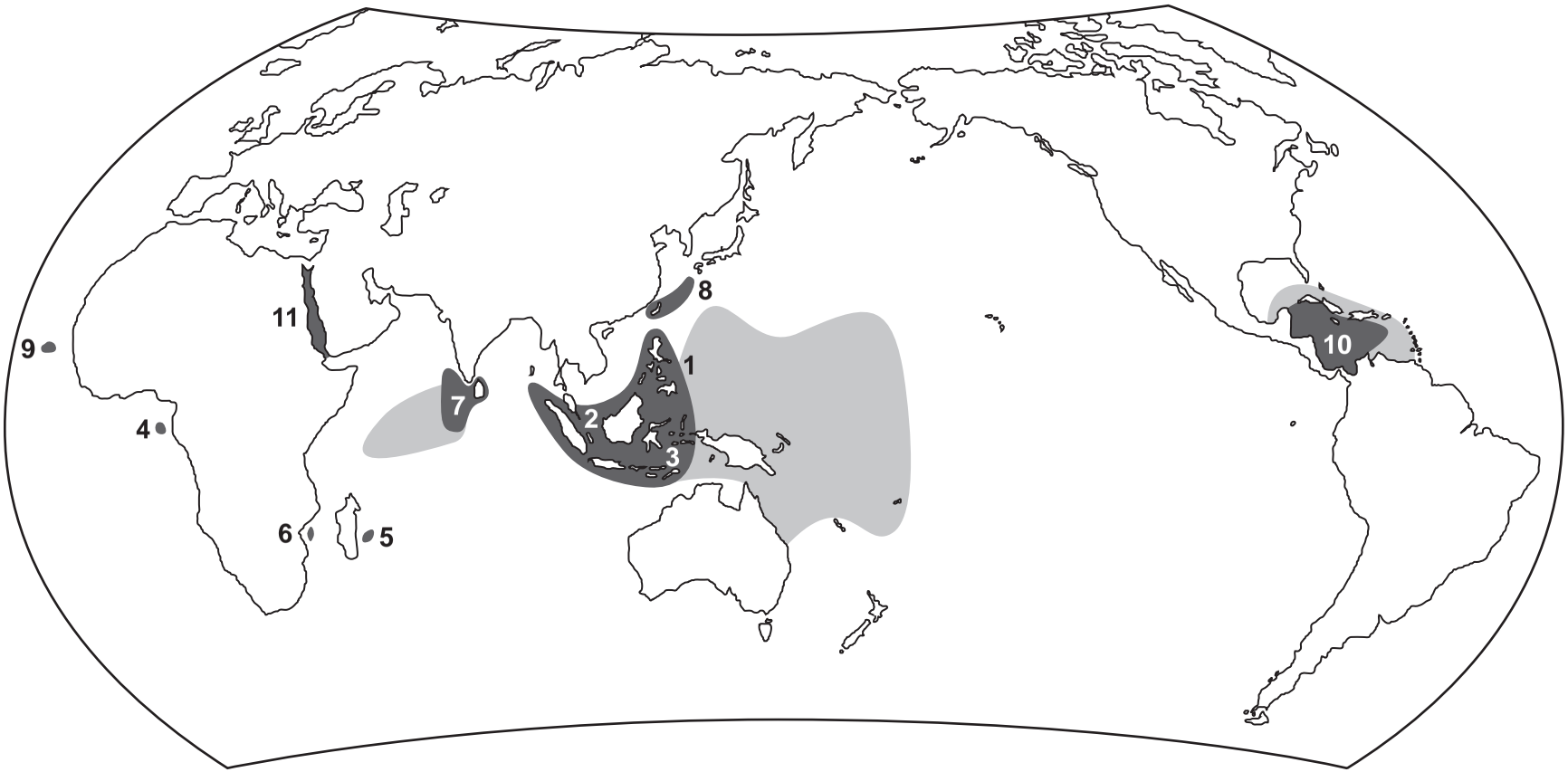

Key

serious threat

moderate threat

1 Philippines
2 Sundaland
3 Wallacea
4 Gulf of Guinea
5 Southern Mascarene Islands
6 Eastern Southern Africa
7 North Indian Ocean
8 Southern Japan, Taiwan and Southern China
9 Cape Verde Islands
10 Western Caribbean
11 The Red Sea and Gulf of Aden

© UCLES 2012

Fig. 3 for Question 5

Some methods to predict and monitor earthquakes

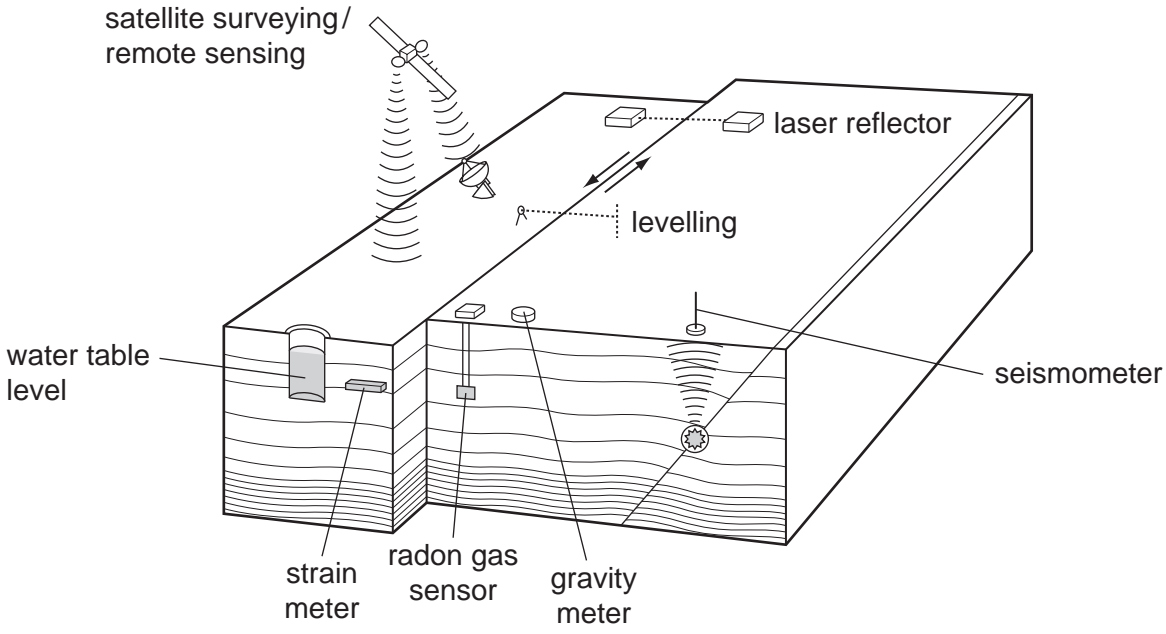

Fig. 4 for Question 7

Some landforms in a hot arid environment

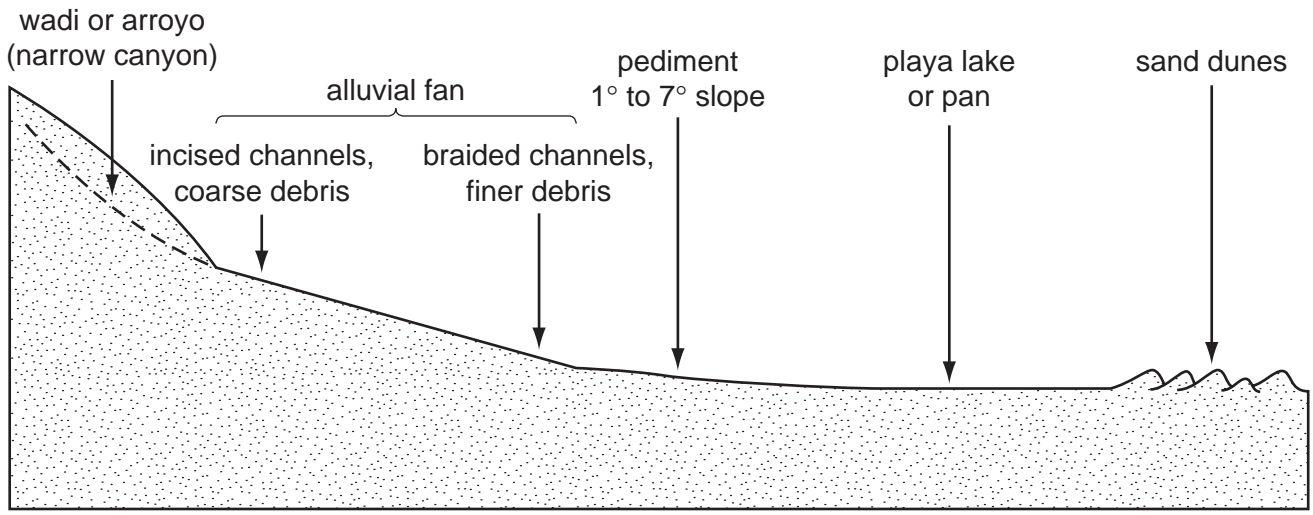

Permission to reproduce items where third-party owned material protected by copyright is included has been sought and cleared where possible. Every reasonable effort has been made by the publisher (UCLES) to trace copyright holders, but if any items requiring clearance have unwittingly been included, the publisher will be pleased to make amends at the earliest possible opportunity.

University of Cambridge International Examinations is part of he Cambridge Assessment Group. Cambridge Assessment is the brand name of University of Cambridge Local Examinations Syndicate (UCLES), which is itself a department of the University of Cambridge.

© UCLES 2012